M8 - 2.7 - Ratios Marbles Notes

You have 3 Blue marbles and 2 Red marbles in a box, a total 5 marbles.

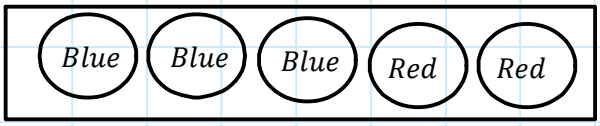

What is the ratio of blue to red marbles?

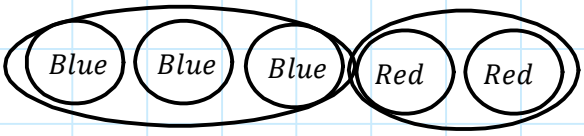

$3\ Blue : 2\ Red$

$b : r$
$3 : 2$

3: 2

Part to Part

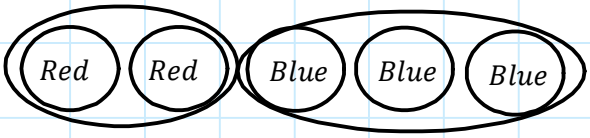

What is the ratio of blue to red marbles?

$2\ Red : 3\ Blue$

2: 3

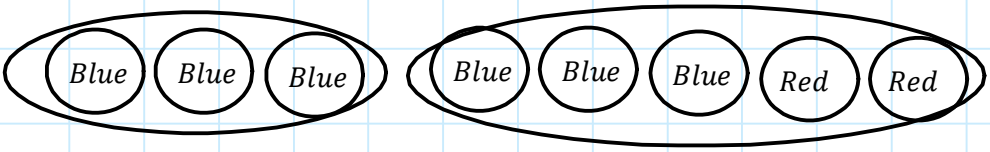

What is the ratio of blue marbles to total marbles?

$3\ Blue : 5\ Total$

3: 5

Part to Total

$r : b : T$
$2 : 3 : 5$

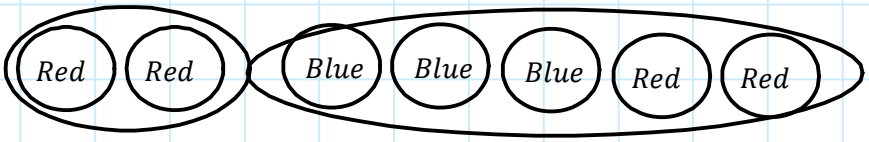

What is the ratio of red marbles to total marbles?

$2\ Red : 5\ Total$

2: 5

If a larger box has 9 Blue marbles in the same ratio as above how many Red marbles and Total marbles are in the box?

$\times 3$ $3\ Blue : 2\ Red$ $\times 3$
$9 : Blue : ?\ Red$

$2 \times 3 = 6$

$6\ Red\ Marbles$

$9\ Blue + 6\ Red = 15\ Marbles$

There are 15 marbles in the larger box

If a larger box has 25 marbles in the same ratio as above how many Red marbles are in the box?